ESCOLA FRANCISCANA ESPAÇO VERDE – Belford Roxo, 24/06/2020

PROFESSORA: Simone TURMA: PRÉ 1

ALUNO (A): _____

ATIVIDADE NO LIVRO DE NATUREZA - PÁGINA: 243;

2ª ETAPA
ATIVIDADES DE CIÊNCIAS

- ANIMAIS DOMÉSTICOS E SELVAGENS

1)

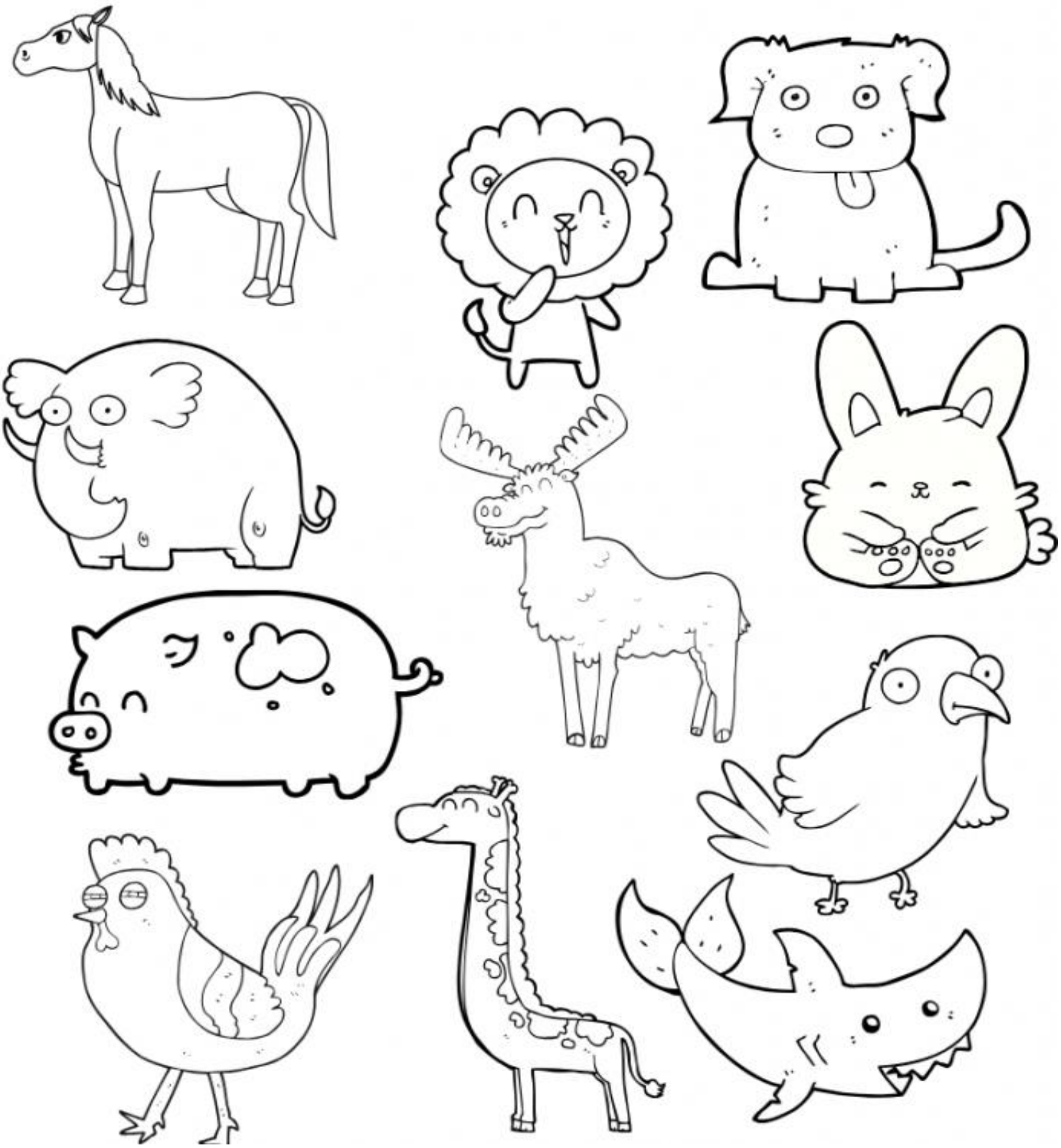

Pinte os animais domésticos e circule os selvagens.

ESCOLA FRANCISCANA ESPAÇO VERDE – Belford Roxo, 24/06/2020

PROFESSORA: Simone TURMA: PRÉ 1

ALUNO (A): _____

- ATIVIDADE NO LIVRO DE MATEMÁTICA - PÁGINAS: 176 E 177.

2ª ETAPA
ATIVIDADES DE MATEMÁTICA

- NUMERAL 11

1)

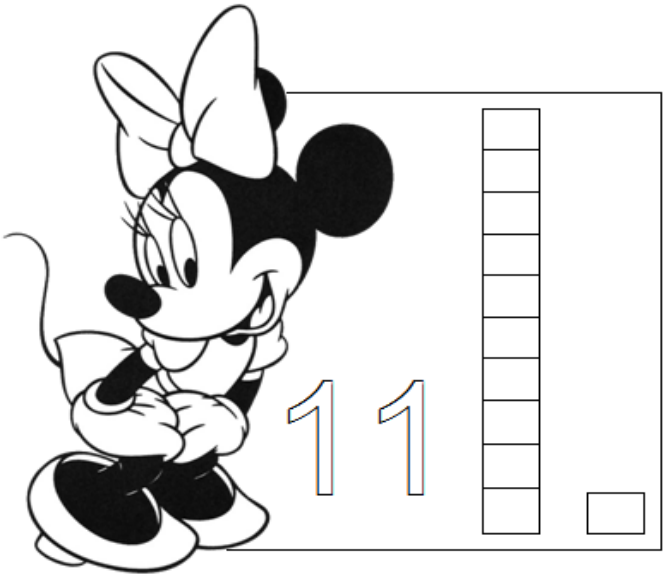

Conte quantos quadradinhos a Minnie possui.

2)

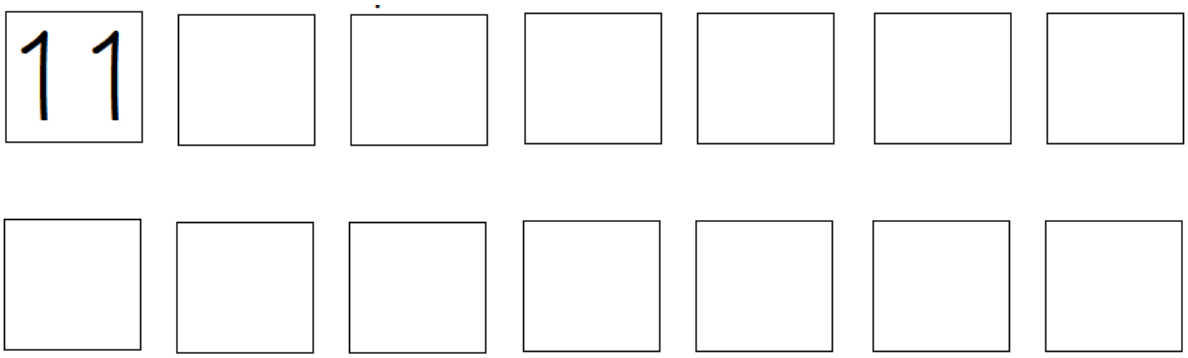

Vamos copiar!

3)

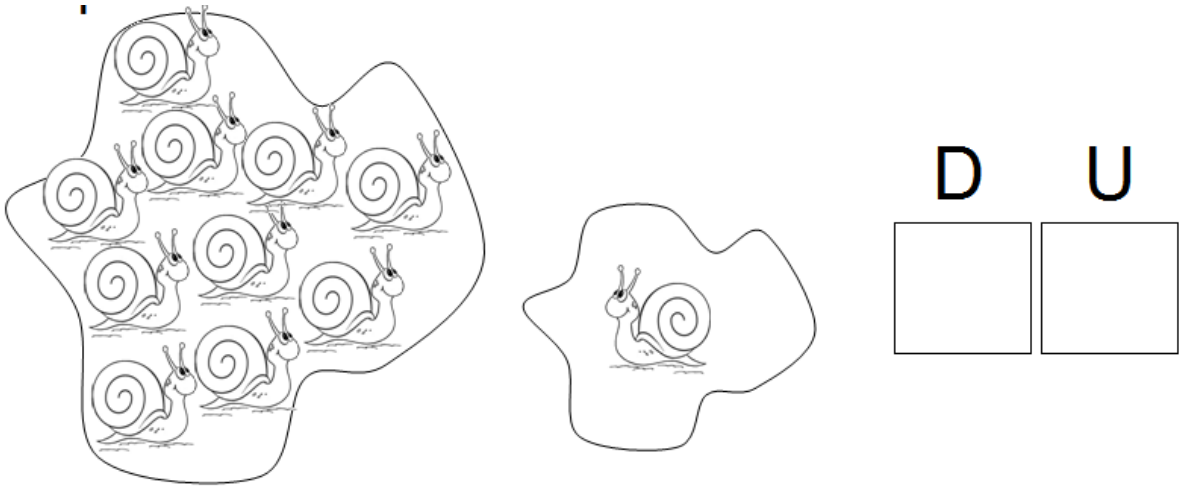

Observe quantos elementos há em cada conjunto e responda: